Measurement Estimating

Name:

Choose 'inches', 'feet', 'centimeters' or 'meters' to fill in the blank.

1) The length of a new pencil is about 7 _____

2) The height of a bowl is about 3 _____

3) The height of a vacuum cleaner is about 4 _____

4) The width of a piece of bread is about 4 _____

5) The height of a door is about 7 _____

6) The height of a state fair ferris wheel is about 200 _____

7) The height of a soup can is about 4 _____

8) The height of a glue stick is about 3 _____

9) The height of a drinking glass is about 7 _____

10) The height of an apple is about 3 _____

11) The height of a birthday candle is about 5 _____

12) The length of a sheet of paper is about 28 _____

13) The height of a clothes dresser is about 1 _____

14) The height of an adult horse is about 2 _____

15) The height of a big screen tv is about 1 _____

16) The length of a loaf of bread is about 30 _____

17) The depth of a large swimming pool is about 3 _____

18) The length of a school bus is about 11 _____

19) The height of a lollipop is about 10 _____

20) The height of a stove is about 1 _____

Answers

1. _____
2. _____
3. _____
4. _____
5. _____
6. _____
7. _____
8. _____
9. _____
10. _____
11. _____
12. _____
13. _____
14. _____
15. _____
16. _____
17. _____
18. _____
19. _____
20. _____

1-10	95	90	85	80	75	70	65	60	55	50
11-20	45	40	35	30	25	20	15	10	5	0

Measurement Estimating

Name: **Answer Key**

Choose 'inches', 'feet', 'centimeters' or 'meters' to fill in the blank.

1) The length of a new pencil is about 7 _____

2) The height of a bowl is about 3 _____

3) The height of a vacuum cleaner is about 4 _____

4) The width of a piece of bread is about 4 _____

5) The height of a door is about 7 _____

6) The height of a state fair ferris wheel is about 200 _____

7) The height of a soup can is about 4 _____

8) The height of a glue stick is about 3 _____

9) The height of a drinking glass is about 7 _____

10) The height of an apple is about 3 _____

11) The height of a birthday candle is about 5 _____

12) The length of a sheet of paper is about 28 _____

13) The height of a clothes dresser is about 1 _____

14) The height of an adult horse is about 2 _____

15) The height of a big screen tv is about 1 _____

16) The length of a loaf of bread is about 30 _____

17) The depth of a large swimming pool is about 3 _____

18) The length of a school bus is about 11 _____

19) The height of a lollipop is about 10 _____

20) The height of a stove is about 1 _____

Answers

1. inches
2. inches
3. feet
4. inches
5. feet
6. feet
7. inches
8. inches
9. inches
10. inches
11. centimeters
12. centimeters
13. meter
14. meters
15. meter
16. centimeters
17. meters
18. meters
19. centimeters
20. meter

1-10	95	90	85	80	75	70	65	60	55	50
11-20	45	40	35	30	25	20	15	10	5	0

Measurement Estimating

Name:

Choose 'inches', 'feet', 'centimeters' or 'meters' to fill in the blank.

1) The length of a new pencil is about 7 _____

2) The height of a bowl is about 3 _____

3) The height of a vacuum cleaner is about 4 _____

4) The width of a piece of bread is about 4 _____

5) The height of a door is about 7 _____

6) The height of a state fair ferris wheel is about 200 _____

7) The height of a soup can is about 4 _____

8) The height of a glue stick is about 3 _____

9) The height of a drinking glass is about 7 _____

10) The height of an apple is about 3 _____

11) The height of a birthday candle is about 5 _____

12) The length of a sheet of paper is about 28 _____

13) The height of a clothes dresser is about 1 _____

14) The height of an adult horse is about 2 _____

15) The height of a big screen tv is about 1 _____

16) The length of a loaf of bread is about 30 _____

17) The depth of a large swimming pool is about 3 _____

18) The length of a school bus is about 11 _____

19) The height of a lollipop is about 10 _____

20) The height of a stove is about 1 _____

Answers

1. _____
2. _____
3. _____
4. _____
5. _____
6. _____
7. _____
8. _____
9. _____
10. _____
11. _____
12. _____
13. _____
14. _____
15. _____
16. _____
17. _____
18. _____
19. _____
20. _____

1-10	95	90	85	80	75	70	65	60	55	50
11-20	45	40	35	30	25	20	15	10	5	0

Measurement Estimating Name:

Choose 'inches', 'feet', 'centimeters' or 'meters' to fill in the blank.

1) The height of a stove is about 3 _____

2) The length of a shoe is about 8 _____

3) The height of a car is about 5 _____

4) The length of a ruler is about 12 _____

5) The height of a vacuum cleaner is about 4 _____

6) The height of a large ketchup bottle is about 9 _____

7) The width of a sheet of paper is about 8 _____

8) The length of a sheet of paper is about 11 _____

9) The height of a outdoor flag pole is about 30 _____

10) The height of a birthday candle is about 2 _____

11) The height of an adult elephant is about 4 _____

12) The height of a glue stick is about 8 _____

13) The height of a drinking glass is about 18 _____

14) The height of a bunk bed is about 2 _____

15) The height of a gallon of milk is about 23 _____

16) The height of a school chalkboard is about 1 _____

17) The length of a Q-Tip is about 8 _____

18) The height of an apple is about 8 _____

19) The length of a house key is about 5 _____

20) The height of a soup can is about 10 _____

Answers

1. _____
2. _____
3. _____
4. _____
5. _____
6. _____
7. _____
8. _____
9. _____
10. _____
11. _____
12. _____
13. _____
14. _____
15. _____
16. _____
17. _____
18. _____
19. _____
20. _____

1-10	95	90	85	80	75	70	65	60	55	50
11-20	45	40	35	30	25	20	15	10	5	0

Measurement Estimating

Name: **Answer Key**

Choose 'inches', 'feet', 'centimeters' or 'meters' to fill in the blank.

1) The height of a stove is about 3 _____
2) The length of a shoe is about 8 _____
3) The height of a car is about 5 _____
4) The length of a ruler is about 12 _____
5) The height of a vacuum cleaner is about 4 _____
6) The height of a large ketchup bottle is about 9 _____
7) The width of a sheet of paper is about 8 _____
8) The length of a sheet of paper is about 11 _____
9) The height of a outdoor flag pole is about 30 _____
10) The height of a birthday candle is about 2 _____
11) The height of an adult elephant is about 4 _____
12) The height of a glue stick is about 8 _____
13) The height of a drinking glass is about 18 _____
14) The height of a bunk bed is about 2 _____
15) The height of a gallon of milk is about 23 _____
16) The height of a school chalkboard is about 1 _____
17) The length of a Q-Tip is about 8 _____
18) The height of an apple is about 8 _____
19) The length of a house key is about 5 _____
20) The height of a soup can is about 10 _____

Answers

1. feet
2. inches
3. feet
4. inches
5. feet
6. inches
7. inches
8. inches
9. feet
10. inches
11. meters
12. centimeters
13. centimeters
14. meters
15. centimeters
16. meter
17. centimeters
18. centimeters
19. centimeters
20. centimeters

1-10	95	90	85	80	75	70	65	60	55	50
11-20	45	40	35	30	25	20	15	10	5	0

Measurement Estimating Name:

Choose 'inches', 'feet', 'centimeters' or 'meters' to fill in the blank.

1) The height of a stove is about 3 _____

2) The length of a shoe is about 8 _____

3) The height of a car is about 5 _____

4) The length of a ruler is about 12 _____

5) The height of a vacuum cleaner is about 4 _____

6) The height of a large ketchup bottle is about 9 _____

7) The width of a sheet of paper is about 8 _____

8) The length of a sheet of paper is about 11 _____

9) The height of a outdoor flag pole is about 30 _____

10) The height of a birthday candle is about 2 _____

11) The height of an adult elephant is about 4 _____

12) The height of a glue stick is about 8 _____

13) The height of a drinking glass is about 18 _____

14) The height of a bunk bed is about 2 _____

15) The height of a gallon of milk is about 23 _____

16) The height of a school chalkboard is about 1 _____

17) The length of a Q-Tip is about 8 _____

18) The height of an apple is about 8 _____

19) The length of a house key is about 5 _____

20) The height of a soup can is about 10 _____

Answers

1. _____
2. _____
3. _____
4. _____
5. _____
6. _____
7. _____
8. _____
9. _____
10. _____
11. _____
12. _____
13. _____
14. _____
15. _____
16. _____
17. _____
18. _____
19. _____
20. _____

1-10	95	90	85	80	75	70	65	60	55	50
11-20	45	40	35	30	25	20	15	10	5	0

Measurement Estimating Name:

Choose 'inches', 'feet', 'centimeters' or 'meters' to fill in the blank.

1) The length of a shoe is about 8 _____

2) The length of a house key is about 2 _____

3) The height of a dog is about 2 _____

4) The height of a outdoor flag pole is about 30 _____

5) The length of a spoon is about 6 _____

6) The height of an adult elephant is about 12 _____

7) The width of a round door knob is about 2 _____

8) The height of a bunk bed is about 6 _____

9) The length of a skateboard is about 30 _____

10) The length of a sailboat is about 35 _____

11) The height of a can of soda is about 10 _____

12) The height of a school chalkboard is about 1 _____

13) The length of a paper clip is about 2 _____

14) The width of a text book is about 25 _____

15) The length of a ruler is about 30 _____

16) The height of a big screen tv is about 1 _____

17) The height of a gallon of milk is about 23 _____

18) The height of refrigerator is about 2 _____

19) The height of a large ketchup bottle is about 22 _____

20) The length of a pen is about 13 _____

Answers

1. _____
2. _____
3. _____
4. _____
5. _____
6. _____
7. _____
8. _____
9. _____
10. _____
11. _____
12. _____
13. _____
14. _____
15. _____
16. _____
17. _____
18. _____
19. _____
20. _____

1-10	95	90	85	80	75	70	65	60	55	50
11-20	45	40	35	30	25	20	15	10	5	0

Measurement Estimating

Name: **Answer Key**

Choose 'inches', 'feet', 'centimeters' or 'meters' to fill in the blank.

1) The length of a shoe is about 8 _____

2) The length of a house key is about 2 _____

3) The height of a dog is about 2 _____

4) The height of a outdoor flag pole is about 30 _____

5) The length of a spoon is about 6 _____

6) The height of an adult elephant is about 12 _____

7) The width of a round door knob is about 2 _____

8) The height of a bunk bed is about 6 _____

9) The length of a skateboard is about 30 _____

10) The length of a sailboat is about 35 _____

11) The height of a can of soda is about 10 _____

12) The height of a school chalkboard is about 1 _____

13) The length of a paper clip is about 2 _____

14) The width of a text book is about 25 _____

15) The length of a ruler is about 30 _____

16) The height of a big screen tv is about 1 _____

17) The height of a gallon of milk is about 23 _____

18) The height of refrigerator is about 2 _____

19) The height of a large ketchup bottle is about 22 _____

20) The length of a pen is about 13 _____

Answers

1. inches
2. inches
3. feet
4. feet
5. inches
6. feet
7. inches
8. feet
9. inches
10. feet
11. centimeters
12. meter
13. centimeters
14. centimeters
15. centimeters
16. meter
17. centimeters
18. meters
19. centimeters
20. centimeters

1-10	95	90	85	80	75	70	65	60	55	50
11-20	45	40	35	30	25	20	15	10	5	0

Measurement Estimating

Name:

Choose 'inches', 'feet', 'centimeters' or 'meters' to fill in the blank.

1) The length of a shoe is about 8 _____

2) The length of a house key is about 2 _____

3) The height of a dog is about 2 _____

4) The height of a outdoor flag pole is about 30 _____

5) The length of a spoon is about 6 _____

6) The height of an adult elephant is about 12 _____

7) The width of a round door knob is about 2 _____

8) The height of a bunk bed is about 6 _____

9) The length of a skateboard is about 30 _____

10) The length of a sailboat is about 35 _____

11) The height of a can of soda is about 10 _____

12) The height of a school chalkboard is about 1 _____

13) The length of a paper clip is about 2 _____

14) The width of a text book is about 25 _____

15) The length of a ruler is about 30 _____

16) The height of a big screen tv is about 1 _____

17) The height of a gallon of milk is about 23 _____

18) The height of refrigerator is about 2 _____

19) The height of a large ketchup bottle is about 22 _____

20) The length of a pen is about 13 _____

Answers

1. _____
2. _____
3. _____
4. _____
5. _____
6. _____
7. _____
8. _____
9. _____
10. _____
11. _____
12. _____
13. _____
14. _____
15. _____
16. _____
17. _____
18. _____
19. _____
20. _____

1-10	95	90	85	80	75	70	65	60	55	50
11-20	45	40	35	30	25	20	15	10	5	0

Measurement Estimating

Name:

Choose 'inches', 'feet', 'centimeters' or 'meters' to fill in the blank.

1) The length of a spoon is about 6 _____

2) The length of a school bus is about 35 _____

3) The height of a cooking pot is about 10 _____

4) The height of a door is about 7 _____

5) The height of refrigerator is about 6 _____

6) The height of a soup can is about 4 _____

7) The height of a dog is about 2 _____

8) The width of a piece of bread is about 4 _____

9) The height of an adult horse is about 6 _____

10) The height of the Statue of Liberty is about 305 _____

11) The height of a stove is about 1 _____

12) The width of a keyboard is about 43 _____

13) The height of a school chalkboard is about 1 _____

14) The length of a school hallway is about 23 _____

15) The length of a toothbrush is about 18 _____

16) The length of a skateboard is about 76 _____

17) The height of a big screen tv is about 1 _____

18) The length of a football field is about 109 _____

19) The height of a vacuum cleaner is about 1 _____

20) The height of a clothes dresser is about 1 _____

Answers

1. _____
2. _____
3. _____
4. _____
5. _____
6. _____
7. _____
8. _____
9. _____
10. _____
11. _____
12. _____
13. _____
14. _____
15. _____
16. _____
17. _____
18. _____
19. _____
20. _____

1-10	95	90	85	80	75	70	65	60	55	50
11-20	45	40	35	30	25	20	15	10	5	0

Measurement Estimating

Name: **Answer Key**

Choose 'inches', 'feet', 'centimeters' or 'meters' to fill in the blank.

1) The length of a spoon is about 6 _____
2) The length of a school bus is about 35 _____
3) The height of a cooking pot is about 10 _____
4) The height of a door is about 7 _____
5) The height of refrigerator is about 6 _____
6) The height of a soup can is about 4 _____
7) The height of a dog is about 2 _____
8) The width of a piece of bread is about 4 _____
9) The height of an adult horse is about 6 _____
10) The height of the Statue of Liberty is about 305 _____
11) The height of a stove is about 1 _____
12) The width of a keyboard is about 43 _____
13) The height of a school chalkboard is about 1 _____
14) The length of a school hallway is about 23 _____
15) The length of a toothbrush is about 18 _____
16) The length of a skateboard is about 76 _____
17) The height of a big screen tv is about 1 _____
18) The length of a football field is about 109 _____
19) The height of a vacuum cleaner is about 1 _____
20) The height of a clothes dresser is about 1 _____

Answers

1. inches
2. feet
3. inches
4. feet
5. feet
6. inches
7. feet
8. inches
9. feet
10. feet
11. meter
12. centimeters
13. meter
14. meters
15. centimeters
16. centimeters
17. meter
18. meters
19. meter
20. meter

1-10	95	90	85	80	75	70	65	60	55	50
11-20	45	40	35	30	25	20	15	10	5	0

Measurement Estimating

Name:

Choose 'inches', 'feet', 'centimeters' or 'meters' to fill in the blank.

1) The length of a spoon is about 6 _____
2) The length of a school bus is about 35 _____
3) The height of a cooking pot is about 10 _____
4) The height of a door is about 7 _____
5) The height of refrigerator is about 6 _____
6) The height of a soup can is about 4 _____
7) The height of a dog is about 2 _____
8) The width of a piece of bread is about 4 _____
9) The height of an adult horse is about 6 _____
10) The height of the Statue of Liberty is about 305 _____
11) The height of a stove is about 1 _____
12) The width of a keyboard is about 43 _____
13) The height of a school chalkboard is about 1 _____
14) The length of a school hallway is about 23 _____
15) The length of a toothbrush is about 18 _____
16) The length of a skateboard is about 76 _____
17) The height of a big screen tv is about 1 _____
18) The length of a football field is about 109 _____
19) The height of a vacuum cleaner is about 1 _____
20) The height of a clothes dresser is about 1 _____

Answers

1. _____
2. _____
3. _____
4. _____
5. _____
6. _____
7. _____
8. _____
9. _____
10. _____
11. _____
12. _____
13. _____
14. _____
15. _____
16. _____
17. _____
18. _____
19. _____
20. _____

1-10	95	90	85	80	75	70	65	60	55	50
11-20	45	40	35	30	25	20	15	10	5	0

Measurement Estimating

Name:

Choose 'inches', 'feet', 'centimeters' or 'meters' to fill in the blank.

1) The length of a Q-Tip is about 3 _____

2) The height of refrigerator is about 6 _____

3) The height of a tennis ball is about 3 _____

4) The height of an apple is about 3 _____

5) The width of a sheet of paper is about 8 _____

6) The length of a loaf of bread is about 12 _____

7) The height of a stove is about 3 _____

8) The height of a school chalkboard is about 4 _____

9) The length of a skateboard is about 30 _____

10) The length of a school bus is about 35 _____

11) The height of a clothes dresser is about 1 _____

12) The height of a car is about 2 _____

13) The height of a vacuum cleaner is about 1 _____

14) The height of a big screen tv is about 1 _____

15) The height of a shovel is about 1 _____

16) The height of an adult elephant is about 4 _____

17) The height of a can of soda is about 10 _____

18) The height of a dog is about 1 _____

19) The height of a door is about 2 _____

20) The width of a keyboard is about 43 _____

Answers

1. _____
2. _____
3. _____
4. _____
5. _____
6. _____
7. _____
8. _____
9. _____
10. _____
11. _____
12. _____
13. _____
14. _____
15. _____
16. _____
17. _____
18. _____
19. _____
20. _____

1-10	95	90	85	80	75	70	65	60	55	50
11-20	45	40	35	30	25	20	15	10	5	0

Measurement Estimating

Name: **Answer Key**

Choose 'inches', 'feet', 'centimeters' or 'meters' to fill in the blank.

1) The length of a Q-Tip is about 3 _____

2) The height of refrigerator is about 6 _____

3) The height of a tennis ball is about 3 _____

4) The height of an apple is about 3 _____

5) The width of a sheet of paper is about 8 _____

6) The length of a loaf of bread is about 12 _____

7) The height of a stove is about 3 _____

8) The height of a school chalkboard is about 4 _____

9) The length of a skateboard is about 30 _____

10) The length of a school bus is about 35 _____

11) The height of a clothes dresser is about 1 _____

12) The height of a car is about 2 _____

13) The height of a vacuum cleaner is about 1 _____

14) The height of a big screen tv is about 1 _____

15) The height of a shovel is about 1 _____

16) The height of an adult elephant is about 4 _____

17) The height of a can of soda is about 10 _____

18) The height of a dog is about 1 _____

19) The height of a door is about 2 _____

20) The width of a keyboard is about 43 _____

Answers

1. inches
2. feet
3. inches
4. inches
5. inches
6. inches
7. feet
8. feet
9. inches
10. feet
11. meter
12. meters
13. meter
14. meter
15. meter
16. meters
17. centimeters
18. meter
19. meters
20. centimeters

1-10	95	90	85	80	75	70	65	60	55	50
11-20	45	40	35	30	25	20	15	10	5	0

Measurement Estimating Name:

Choose 'inches', 'feet', 'centimeters' or 'meters' to fill in the blank.

1) The length of a Q-Tip is about 3 _____

2) The height of refrigerator is about 6 _____

3) The height of a tennis ball is about 3 _____

4) The height of an apple is about 3 _____

5) The width of a sheet of paper is about 8 _____

6) The length of a loaf of bread is about 12 _____

7) The height of a stove is about 3 _____

8) The height of a school chalkboard is about 4 _____

9) The length of a skateboard is about 30 _____

10) The length of a school bus is about 35 _____

11) The height of a clothes dresser is about 1 _____

12) The height of a car is about 2 _____

13) The height of a vacuum cleaner is about 1 _____

14) The height of a big screen tv is about 1 _____

15) The height of a shovel is about 1 _____

16) The height of an adult elephant is about 4 _____

17) The height of a can of soda is about 10 _____

18) The height of a dog is about 1 _____

19) The height of a door is about 2 _____

20) The width of a keyboard is about 43 _____

Answers

1. _____
2. _____
3. _____
4. _____
5. _____
6. _____
7. _____
8. _____
9. _____
10. _____
11. _____
12. _____
13. _____
14. _____
15. _____
16. _____
17. _____
18. _____
19. _____
20. _____

1-10	95	90	85	80	75	70	65	60	55	50
11-20	45	40	35	30	25	20	15	10	5	0

Measurement Estimating

Name:

Choose 'inches', 'feet', 'centimeters' or 'meters' to fill in the blank.

1) The height of a school chalkboard is about 4 _____

2) The height of a bunk bed is about 6 _____

3) The length of a new pencil is about 7 _____

4) The length of a toothbrush is about 7 _____

5) The height of a stove is about 3 _____

6) The height of a drinking glass is about 7 _____

7) The width of a keyboard is about 17 _____

8) The length of a ruler is about 12 _____

9) The height of a tennis ball is about 3 _____

10) The width of a piece of bread is about 4 _____

11) The height of a lollipop is about 10 _____

12) The height of a recliner is about 1 _____

13) The height of refrigerator is about 2 _____

14) The height of a gallon of milk is about 23 _____

15) The height of a state fair ferris wheel is about 60 _____

16) The height of a salt shacker is about 8 _____

17) The height of a car is about 2 _____

18) The height of a can of soda is about 10 _____

19) The height of the Statue of Liberty is about 93 _____

20) The length of a paper clip is about 2 _____

Answers

1. _____
2. _____
3. _____
4. _____
5. _____
6. _____
7. _____
8. _____
9. _____
10. _____
11. _____
12. _____
13. _____
14. _____
15. _____
16. _____
17. _____
18. _____
19. _____
20. _____

1-10	95	90	85	80	75	70	65	60	55	50
11-20	45	40	35	30	25	20	15	10	5	0

Measurement Estimating

Name: **Answer Key**

Choose 'inches', 'feet', 'centimeters' or 'meters' to fill in the blank.

1) The height of a school chalkboard is about 4 _____

2) The height of a bunk bed is about 6 _____

3) The length of a new pencil is about 7 _____

4) The length of a toothbrush is about 7 _____

5) The height of a stove is about 3 _____

6) The height of a drinking glass is about 7 _____

7) The width of a keyboard is about 17 _____

8) The length of a ruler is about 12 _____

9) The height of a tennis ball is about 3 _____

10) The width of a piece of bread is about 4 _____

11) The height of a lollipop is about 10 _____

12) The height of a recliner is about 1 _____

13) The height of refrigerator is about 2 _____

14) The height of a gallon of milk is about 23 _____

15) The height of a state fair ferris wheel is about 60 _____

16) The height of a salt shacker is about 8 _____

17) The height of a car is about 2 _____

18) The height of a can of soda is about 10 _____

19) The height of the Statue of Liberty is about 93 _____

20) The length of a paper clip is about 2 _____

Answers

1. feet
2. feet
3. inches
4. inches
5. feet
6. inches
7. inches
8. inches
9. inches
10. inches
11. centimeters
12. meter
13. meters
14. centimeters
15. meters
16. centimeters
17. meters
18. centimeters
19. meters
20. centimeters

1-10	95	90	85	80	75	70	65	60	55	50
11-20	45	40	35	30	25	20	15	10	5	0

Measurement Estimating

Name:

Choose 'inches', 'feet', 'centimeters' or 'meters' to fill in the blank.

1) The height of a school chalkboard is about 4 _____

2) The height of a bunk bed is about 6 _____

3) The length of a new pencil is about 7 _____

4) The length of a toothbrush is about 7 _____

5) The height of a stove is about 3 _____

6) The height of a drinking glass is about 7 _____

7) The width of a keyboard is about 17 _____

8) The length of a ruler is about 12 _____

9) The height of a tennis ball is about 3 _____

10) The width of a piece of bread is about 4 _____

11) The height of a lollipop is about 10 _____

12) The height of a recliner is about 1 _____

13) The height of refrigerator is about 2 _____

14) The height of a gallon of milk is about 23 _____

15) The height of a state fair ferris wheel is about 60 _____

16) The height of a salt shacker is about 8 _____

17) The height of a car is about 2 _____

18) The height of a can of soda is about 10 _____

19) The height of the Statue of Liberty is about 93 _____

20) The length of a paper clip is about 2 _____

Answers

1. _____
2. _____
3. _____
4. _____
5. _____
6. _____
7. _____
8. _____
9. _____
10. _____
11. _____
12. _____
13. _____
14. _____
15. _____
16. _____
17. _____
18. _____
19. _____
20. _____

1-10	95	90	85	80	75	70	65	60	55	50
11-20	45	40	35	30	25	20	15	10	5	0

Measurement Estimating

Name:

Choose 'inches', 'feet', 'centimeters' or 'meters' to fill in the blank.

1) The length of a toothbrush is about 7 _____

2) The length of a skateboard is about 30 _____

3) The height of a big screen tv is about 3 _____

4) The length of a school hallway is about 75 _____

5) The width of a piece of bread is about 4 _____

6) The height of a outdoor flag pole is about 30 _____

7) The length of a new pencil is about 7 _____

8) The depth of a large swimming pool is about 10 _____

9) The height of a bunk bed is about 6 _____

10) The width of a sheet of paper is about 8 _____

11) The height of a bicycle is about 1 _____

12) The height of a vacuum cleaner is about 1 _____

13) The height of a can of soda is about 10 _____

14) The height of a school chalkboard is about 1 _____

15) The height of a box of cereal is about 30 _____

16) The height of refrigerator is about 2 _____

17) The length of a pen is about 13 _____

18) The length of a sheet of paper is about 28 _____

19) The height of a stove is about 1 _____

20) The length of a sailboat is about 11 _____

Answers

1. _____
2. _____
3. _____
4. _____
5. _____
6. _____
7. _____
8. _____
9. _____
10. _____
11. _____
12. _____
13. _____
14. _____
15. _____
16. _____
17. _____
18. _____
19. _____
20. _____

1-10	95	90	85	80	75	70	65	60	55	50
11-20	45	40	35	30	25	20	15	10	5	0

Measurement Estimating

Name: **Answer Key**

Choose 'inches', 'feet', 'centimeters' or 'meters' to fill in the blank.

1) The length of a toothbrush is about 7 _____

2) The length of a skateboard is about 30 _____

3) The height of a big screen tv is about 3 _____

4) The length of a school hallway is about 75 _____

5) The width of a piece of bread is about 4 _____

6) The height of a outdoor flag pole is about 30 _____

7) The length of a new pencil is about 7 _____

8) The depth of a large swimming pool is about 10 _____

9) The height of a bunk bed is about 6 _____

10) The width of a sheet of paper is about 8 _____

11) The height of a bicycle is about 1 _____

12) The height of a vacuum cleaner is about 1 _____

13) The height of a can of soda is about 10 _____

14) The height of a school chalkboard is about 1 _____

15) The height of a box of cereal is about 30 _____

16) The height of refrigerator is about 2 _____

17) The length of a pen is about 13 _____

18) The length of a sheet of paper is about 28 _____

19) The height of a stove is about 1 _____

20) The length of a sailboat is about 11 _____

Answers

1. inches
2. inches
3. feet
4. feet
5. inches
6. feet
7. inches
8. feet
9. feet
10. inches
11. meter
12. meter
13. centimeters
14. meter
15. centimeters
16. meters
17. centimeters
18. centimeters
19. meter
20. meters

1-10	95	90	85	80	75	70	65	60	55	50
11-20	45	40	35	30	25	20	15	10	5	0

Measurement Estimating Name:

Choose 'inches', 'feet', 'centimeters' or 'meters' to fill in the blank.

1) The length of a toothbrush is about 7 _____

2) The length of a skateboard is about 30 _____

3) The height of a big screen tv is about 3 _____

4) The length of a school hallway is about 75 _____

5) The width of a piece of bread is about 4 _____

6) The height of a outdoor flag pole is about 30 _____

7) The length of a new pencil is about 7 _____

8) The depth of a large swimming pool is about 10 _____

9) The height of a bunk bed is about 6 _____

10) The width of a sheet of paper is about 8 _____

11) The height of a bicycle is about 1 _____

12) The height of a vacuum cleaner is about 1 _____

13) The height of a can of soda is about 10 _____

14) The height of a school chalkboard is about 1 _____

15) The height of a box of cereal is about 30 _____

16) The height of refrigerator is about 2 _____

17) The length of a pen is about 13 _____

18) The length of a sheet of paper is about 28 _____

19) The height of a stove is about 1 _____

20) The length of a sailboat is about 11 _____

Answers

1. _____
2. _____
3. _____
4. _____
5. _____
6. _____
7. _____
8. _____
9. _____
10. _____
11. _____
12. _____
13. _____
14. _____
15. _____
16. _____
17. _____
18. _____
19. _____
20. _____

1-10	95	90	85	80	75	70	65	60	55	50
11-20	45	40	35	30	25	20	15	10	5	0

Measurement Estimating

Name:

Choose 'inches', 'feet', 'centimeters' or 'meters' to fill in the blank.

1) The height of a can of soda is about 4 _____

2) The height of a bicycle is about 3 _____

3) The length of a skateboard is about 30 _____

4) The height of a vacuum cleaner is about 4 _____

5) The height of a shovel is about 4 _____

6) The length of a hammer is about 16 _____

7) The height of a outdoor flag pole is about 30 _____

8) The height of a stove is about 3 _____

9) The height of a bunk bed is about 6 _____

10) The height of a birthday candle is about 2 _____

11) The height of an apple is about 8 _____

12) The height of a box of cereal is about 30 _____

13) The height of a soup can is about 10 _____

14) The height of a gallon of milk is about 23 _____

15) The width of a round door knob is about 6 _____

16) The length of a school hallway is about 23 _____

17) The height of a bowl is about 8 _____

18) The width of a sheet of paper is about 21 _____

19) The length of a toothbrush is about 18 _____

20) The width of a DVD case is about 14 _____

Answers

1. _____
2. _____
3. _____
4. _____
5. _____
6. _____
7. _____
8. _____
9. _____
10. _____
11. _____
12. _____
13. _____
14. _____
15. _____
16. _____
17. _____
18. _____
19. _____
20. _____

1-10	95	90	85	80	75	70	65	60	55	50
11-20	45	40	35	30	25	20	15	10	5	0

Measurement Estimating

Name: **Answer Key**

Choose 'inches', 'feet', 'centimeters' or 'meters' to fill in the blank.

1) The height of a can of soda is about 4 _____
2) The height of a bicycle is about 3 _____
3) The length of a skateboard is about 30 _____
4) The height of a vacuum cleaner is about 4 _____
5) The height of a shovel is about 4 _____
6) The length of a hammer is about 16 _____
7) The height of a outdoor flag pole is about 30 _____
8) The height of a stove is about 3 _____
9) The height of a bunk bed is about 6 _____
10) The height of a birthday candle is about 2 _____
11) The height of an apple is about 8 _____
12) The height of a box of cereal is about 30 _____
13) The height of a soup can is about 10 _____
14) The height of a gallon of milk is about 23 _____
15) The width of a round door knob is about 6 _____
16) The length of a school hallway is about 23 _____
17) The height of a bowl is about 8 _____
18) The width of a sheet of paper is about 21 _____
19) The length of a toothbrush is about 18 _____
20) The width of a DVD case is about 14 _____

Answers

1. inches
2. feet
3. inches
4. feet
5. feet
6. inches
7. feet
8. feet
9. feet
10. inches
11. centimeters
12. centimeters
13. centimeters
14. centimeters
15. centimeters
16. meters
17. centimeters
18. centimeters
19. centimeters
20. centimeters

1-10	95	90	85	80	75	70	65	60	55	50
11-20	45	40	35	30	25	20	15	10	5	0

Measurement Estimating Name:

Choose 'inches', 'feet', 'centimeters' or 'meters' to fill in the blank.

1) The height of a can of soda is about 4 _____

2) The height of a bicycle is about 3 _____

3) The length of a skateboard is about 30 _____

4) The height of a vacuum cleaner is about 4 _____

5) The height of a shovel is about 4 _____

6) The length of a hammer is about 16 _____

7) The height of a outdoor flag pole is about 30 _____

8) The height of a stove is about 3 _____

9) The height of a bunk bed is about 6 _____

10) The height of a birthday candle is about 2 _____

11) The height of an apple is about 8 _____

12) The height of a box of cereal is about 30 _____

13) The height of a soup can is about 10 _____

14) The height of a gallon of milk is about 23 _____

15) The width of a round door knob is about 6 _____

16) The length of a school hallway is about 23 _____

17) The height of a bowl is about 8 _____

18) The width of a sheet of paper is about 21 _____

19) The length of a toothbrush is about 18 _____

20) The width of a DVD case is about 14 _____

Answers

1. _____
2. _____
3. _____
4. _____
5. _____
6. _____
7. _____
8. _____
9. _____
10. _____
11. _____
12. _____
13. _____
14. _____
15. _____
16. _____
17. _____
18. _____
19. _____
20. _____

1-10	95	90	85	80	75	70	65	60	55	50
11-20	45	40	35	30	25	20	15	10	5	0

Measurement Estimating

Name:

Choose 'inches', 'feet', 'centimeters' or 'meters' to fill in the blank.

1) The height of a clothes dresser is about 3 _____

2) The length of a sailboat is about 35 _____

3) The length of a school hallway is about 75 _____

4) The height of an adult elephant is about 12 _____

5) The height of a state fair ferris wheel is about 200 _____

6) The length of a paper clip is about 1 _____

7) The height of a bunk bed is about 6 _____

8) The height of a drinking glass is about 7 _____

9) The height of a gallon of milk is about 9 _____

10) The length of a house key is about 2 _____

11) The height of the Statue of Liberty is about 93 _____

12) The height of an apple is about 8 _____

13) The height of a big screen tv is about 1 _____

14) The length of a skateboard is about 76 _____

15) The depth of a large swimming pool is about 3 _____

16) The width of a sheet of paper is about 21 _____

17) The length of a shoe is about 20 _____

18) The height of a dog is about 1 _____

19) The width of a piece of bread is about 10 _____

20) The width of a keyboard is about 43 _____

Answers

1. _____
2. _____
3. _____
4. _____
5. _____
6. _____
7. _____
8. _____
9. _____
10. _____
11. _____
12. _____
13. _____
14. _____
15. _____
16. _____
17. _____
18. _____
19. _____
20. _____

1-10	95	90	85	80	75	70	65	60	55	50
11-20	45	40	35	30	25	20	15	10	5	0

Measurement Estimating

Name: **Answer Key**

Choose 'inches', 'feet', 'centimeters' or 'meters' to fill in the blank.

1) The height of a clothes dresser is about 3 _____
2) The length of a sailboat is about 35 _____
3) The length of a school hallway is about 75 _____
4) The height of an adult elephant is about 12 _____
5) The height of a state fair ferris wheel is about 200 _____
6) The length of a paper clip is about 1 _____
7) The height of a bunk bed is about 6 _____
8) The height of a drinking glass is about 7 _____
9) The height of a gallon of milk is about 9 _____
10) The length of a house key is about 2 _____
11) The height of the Statue of Liberty is about 93 _____
12) The height of an apple is about 8 _____
13) The height of a big screen tv is about 1 _____
14) The length of a skateboard is about 76 _____
15) The depth of a large swimming pool is about 3 _____
16) The width of a sheet of paper is about 21 _____
17) The length of a shoe is about 20 _____
18) The height of a dog is about 1 _____
19) The width of a piece of bread is about 10 _____
20) The width of a keyboard is about 43 _____

Answers

1. feet
2. feet
3. feet
4. feet
5. feet
6. inch
7. feet
8. inches
9. inches
10. inches
11. meters
12. centimeters
13. meter
14. centimeters
15. meters
16. centimeters
17. centimeters
18. meter
19. centimeters
20. centimeters

1-10	95	90	85	80	75	70	65	60	55	50
11-20	45	40	35	30	25	20	15	10	5	0

Measurement Estimating

Name:

Choose 'inches', 'feet', 'centimeters' or 'meters' to fill in the blank.

1) The height of a clothes dresser is about 3 _____

2) The length of a sailboat is about 35 _____

3) The length of a school hallway is about 75 _____

4) The height of an adult elephant is about 12 _____

5) The height of a state fair ferris wheel is about 200 _____

6) The length of a paper clip is about 1 _____

7) The height of a bunk bed is about 6 _____

8) The height of a drinking glass is about 7 _____

9) The height of a gallon of milk is about 9 _____

10) The length of a house key is about 2 _____

11) The height of the Statue of Liberty is about 93 _____

12) The height of an apple is about 8 _____

13) The height of a big screen tv is about 1 _____

14) The length of a skateboard is about 76 _____

15) The depth of a large swimming pool is about 3 _____

16) The width of a sheet of paper is about 21 _____

17) The length of a shoe is about 20 _____

18) The height of a dog is about 1 _____

19) The width of a piece of bread is about 10 _____

20) The width of a keyboard is about 43 _____

Answers

1. _____
2. _____
3. _____
4. _____
5. _____
6. _____
7. _____
8. _____
9. _____
10. _____
11. _____
12. _____
13. _____
14. _____
15. _____
16. _____
17. _____
18. _____
19. _____
20. _____

1-10	95	90	85	80	75	70	65	60	55	50
11-20	45	40	35	30	25	20	15	10	5	0

Measurement Estimating

Name:

Choose 'inches', 'feet', 'centimeters' or 'meters' to fill in the blank.

1) The height of a stove is about 3 _____

2) The length of a ruler is about 12 _____

3) The width of a round door knob is about 2 _____

4) The length of a Q-Tip is about 3 _____

5) The height of a dog is about 2 _____

6) The length of a sailboat is about 35 _____

7) The height of a birthday candle is about 2 _____

8) The length of a school bus is about 35 _____

9) The height of a tennis ball is about 3 _____

10) The length of a pen is about 5 _____

11) The height of refrigerator is about 2 _____

12) The height of a big screen tv is about 1 _____

13) The height of the Statue of Liberty is about 93 _____

14) The length of a shoe is about 20 _____

15) The height of a bowl is about 8 _____

16) The length of a school hallway is about 23 _____

17) The height of a salt shacker is about 8 _____

18) The height of a school chalkboard is about 1 _____

19) The length of a spoon is about 15 _____

20) The height of a drinking glass is about 18 _____

Answers

1. _____
2. _____
3. _____
4. _____
5. _____
6. _____
7. _____
8. _____
9. _____
10. _____
11. _____
12. _____
13. _____
14. _____
15. _____
16. _____
17. _____
18. _____
19. _____
20. _____

1-10	95	90	85	80	75	70	65	60	55	50
11-20	45	40	35	30	25	20	15	10	5	0

Measurement Estimating

Name: **Answer Key**

Choose 'inches', 'feet', 'centimeters' or 'meters' to fill in the blank.

1) The height of a stove is about 3 _____
2) The length of a ruler is about 12 _____
3) The width of a round door knob is about 2 _____
4) The length of a Q-Tip is about 3 _____
5) The height of a dog is about 2 _____
6) The length of a sailboat is about 35 _____
7) The height of a birthday candle is about 2 _____
8) The length of a school bus is about 35 _____
9) The height of a tennis ball is about 3 _____
10) The length of a pen is about 5 _____
11) The height of refrigerator is about 2 _____
12) The height of a big screen tv is about 1 _____
13) The height of the Statue of Liberty is about 93 _____
14) The length of a shoe is about 20 _____
15) The height of a bowl is about 8 _____
16) The length of a school hallway is about 23 _____
17) The height of a salt shacker is about 8 _____
18) The height of a school chalkboard is about 1 _____
19) The length of a spoon is about 15 _____
20) The height of a drinking glass is about 18 _____

Answers

1. feet
2. inches
3. inches
4. inches
5. feet
6. feet
7. inches
8. feet
9. inches
10. inches
11. meters
12. meter
13. meters
14. centimeters
15. centimeters
16. meters
17. centimeters
18. meter
19. centimeters
20. centimeters

1-10	95	90	85	80	75	70	65	60	55	50
11-20	45	40	35	30	25	20	15	10	5	0

Measurement Estimating Name:

Choose 'inches', 'feet', 'centimeters' or 'meters' to fill in the blank.

1) The height of a stove is about 3 _____

2) The length of a ruler is about 12 _____

3) The width of a round door knob is about 2 _____

4) The length of a Q-Tip is about 3 _____

5) The height of a dog is about 2 _____

6) The length of a sailboat is about 35 _____

7) The height of a birthday candle is about 2 _____

8) The length of a school bus is about 35 _____

9) The height of a tennis ball is about 3 _____

10) The length of a pen is about 5 _____

11) The height of refrigerator is about 2 _____

12) The height of a big screen tv is about 1 _____

13) The height of the Statue of Liberty is about 93 _____

14) The length of a shoe is about 20 _____

15) The height of a bowl is about 8 _____

16) The length of a school hallway is about 23 _____

17) The height of a salt shacker is about 8 _____

18) The height of a school chalkboard is about 1 _____

19) The length of a spoon is about 15 _____

20) The height of a drinking glass is about 18 _____

Answers

1. _____
2. _____
3. _____
4. _____
5. _____
6. _____
7. _____
8. _____
9. _____
10. _____
11. _____
12. _____
13. _____
14. _____
15. _____
16. _____
17. _____
18. _____
19. _____
20. _____

1-10	95	90	85	80	75	70	65	60	55	50
11-20	45	40	35	30	25	20	15	10	5	0